PRACTICE – TRIANGLE CONGRUENCE Name _____

Use a **complete** flowchart to show that each pair of triangles is congruent. Mark the diagram to match what is said in the bubbles.

1.

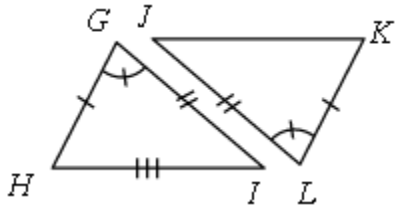

2.

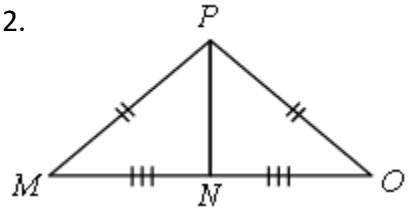

3.

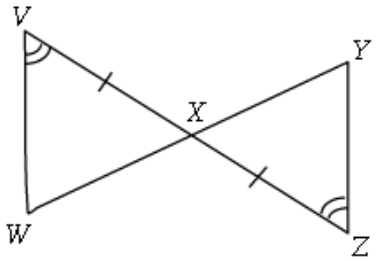

4.

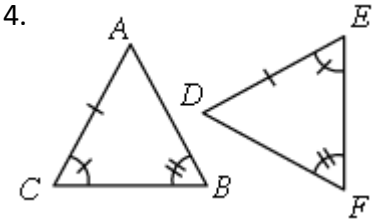

5.

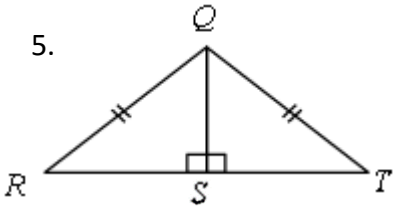

6.

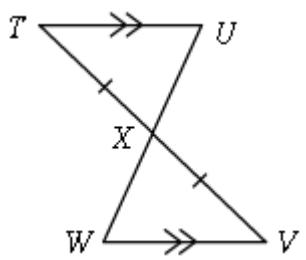